EXTRA PRACTICE — Exercises

Copyright ® 2003 by Videotext *Interactive*

Unit III – First Degree Relations with Two Placeholders
Part B – Special Cases of Solution Sets
Lesson 3 – Absolute Value

Graph the solution set for each of the following absolute value relations given in the form $y = a|x|$, using the pattern shown in the examples.

1. $y = 3|x|$
2. $y = \frac{-3}{4}|x|$
3. $y = {}^{-}2|x|$

Graph the solution set for each of the following absolute value relations in the form $y = a|x - b|$, using the pattern shown in the examples.

4. $y = 2|x + 3|$
5. $y = \frac{2}{3}|x - 1|$
6. $y = -|x + 4|$

Graph the solution set for each of the following absolute value relations in the form $y = a|x| + c$, using the pattern shown in the examples.

7. $y = -|x| - 1$
8. $y = {}^{-}2|x| + 4$
9. $y = 2|x| - 5$

Graph the solution set for each of the following absolute value relations in the form $y = a|x - b| + c$, using the pattern shown in the examples.

10. $y = 2|x - 2| + 2$
11. $y = \frac{{}^{-}2}{3}|x + 1| - 2$
12. $3y + 3 = 2|x|$

EXTRA PRACTICE — Answer Key

Copyright ® 2003 by Videotext *Interactive*

Unit III – First Degree Relations with Two Placeholders
Part B – Special Cases of Solution Sets
Lesson 3 – Absolute Value

Graph the solution set for each of the following absolute value relations given in the form $y = a|x|$, using the pattern shown in the examples.

1.

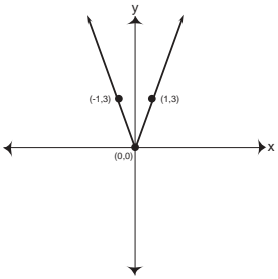

2.

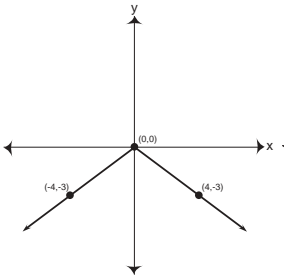

3.

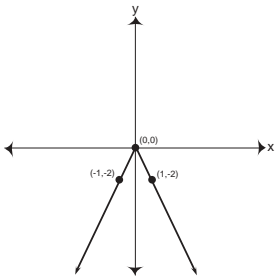

Graph the solution set for each of the following absolute value relations in the form $y = a|x - b|$, using the pattern shown in the examples.

4.

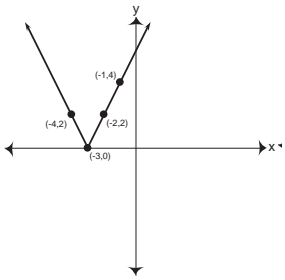

5.

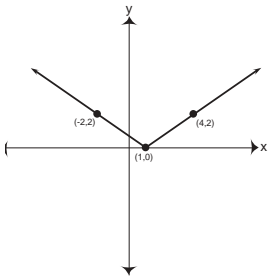

6.

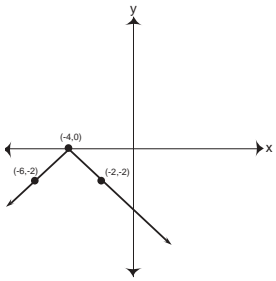

Graph the solution set for each of the following absolute value relations in the form $y = a|x| + c$, using the pattern shown in the examples.

7.

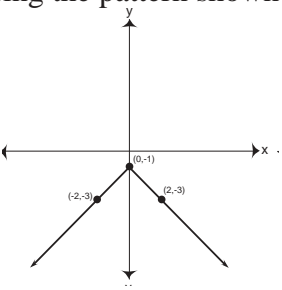

8.

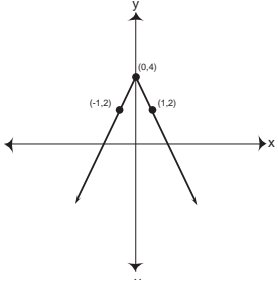

9.

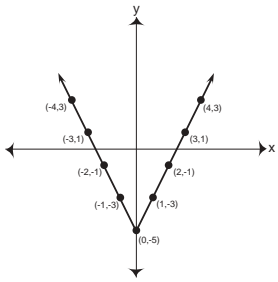

Graph the solution set for each of the following absolute value relations in the form $y = a|x - b| + c$, using the pattern shown in the examples.

10.

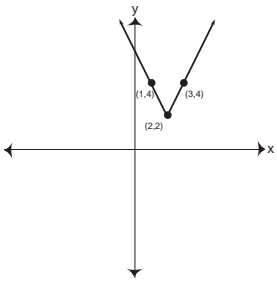

11.

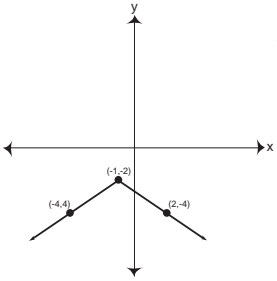

12.

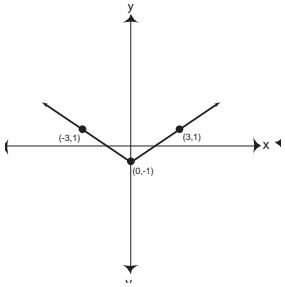